# Proportions/Percents Workout 17

Name _____

Fill in the blanks to find 42% of 24, _____.

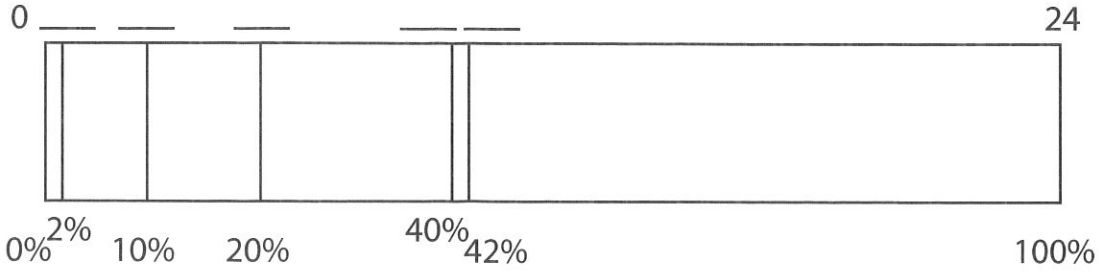


Fill in the blanks to find 49% of 24, _____.

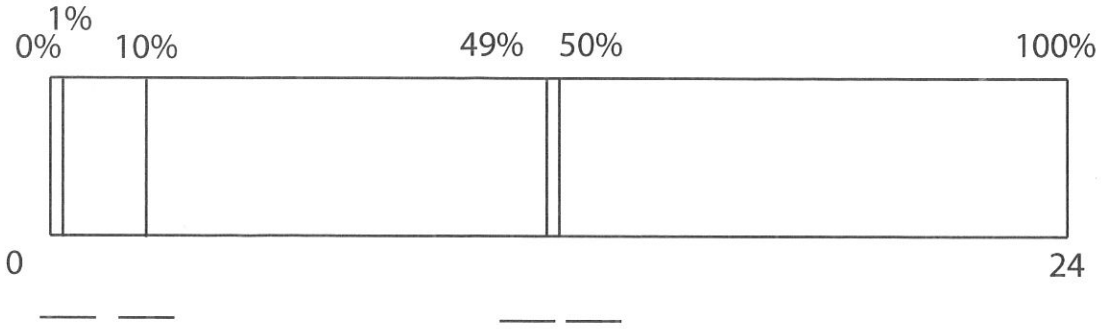


Fill in the blanks to find 130% of 24, _____.

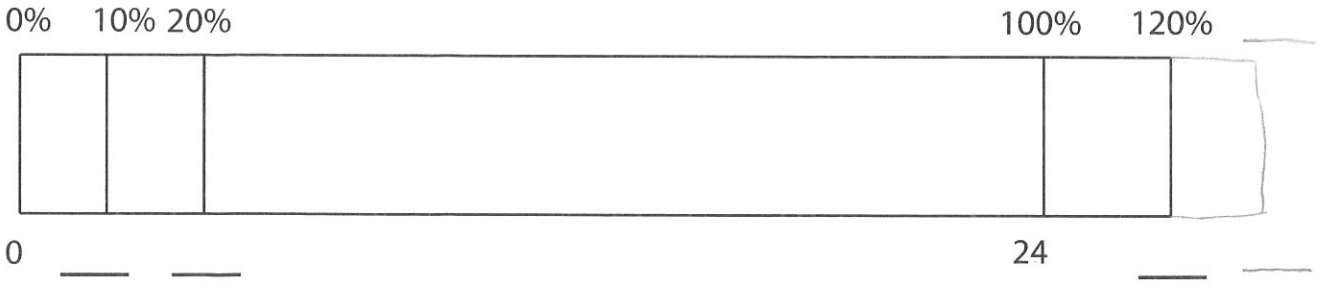


Show your strategy for finding 90% of 24. 90% of 24 is _____.

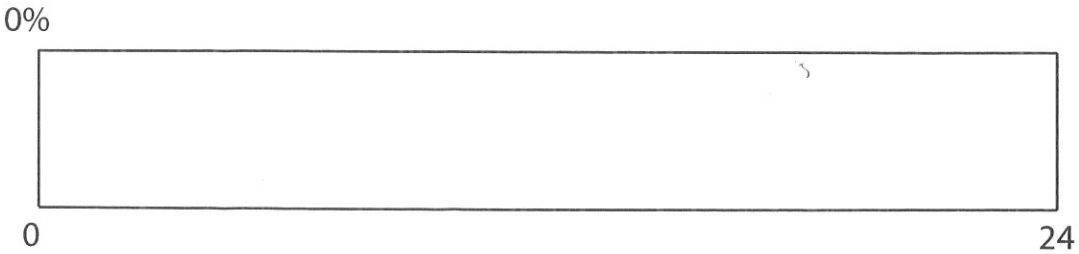




©2014 Pamela Weber Harris from *Lessons and Activities for Building Powerful Numeracy*. Portsmouth, NH: Heinemann.