Proportions/Percents Workout 18

Name _____

Fill in the blanks to find 95% of 36, _____.

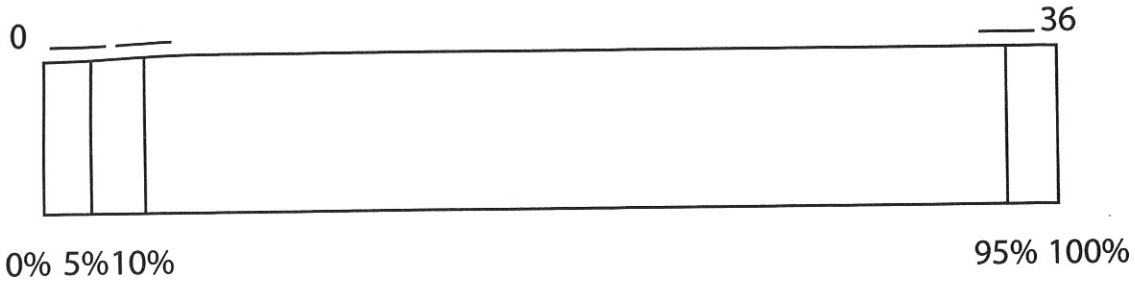

Fill in the blanks to find 33% of 36, _____.

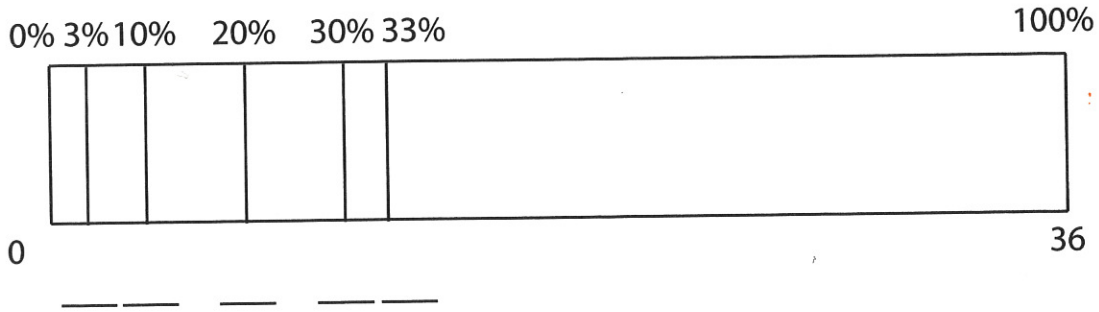

Fill in the blanks to find 78% of 36, _____.

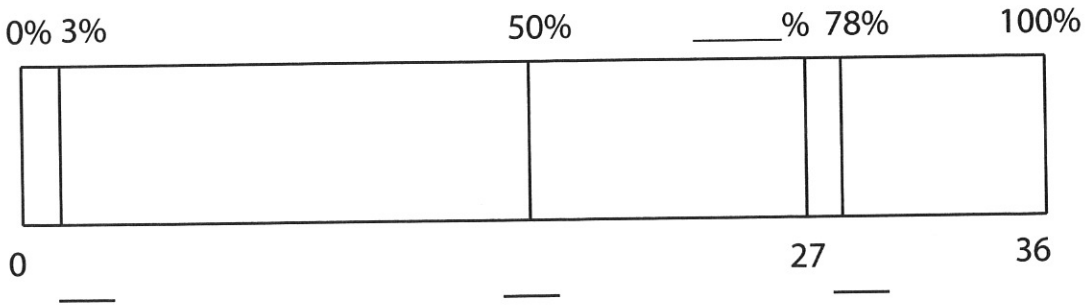

Show your strategy for finding 36% of 78. 36% of 78 is _____.

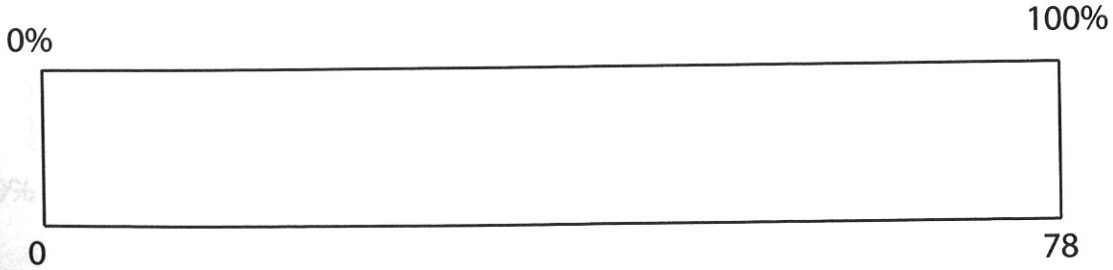

©2014 Pamela Weber Harris from *Lessons and Activities for Building Powerful Numeracy*. Portsmouth, NH: Heinemann.